









# ADDIZIONARE DECINE E UNITÀ



QUANTI VASSOI CI SONO IN TUTTO?

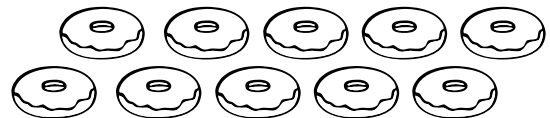
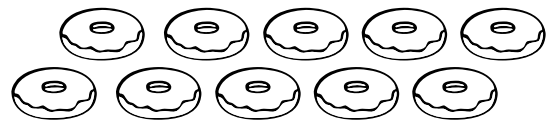
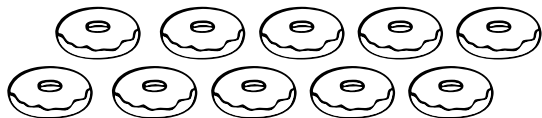
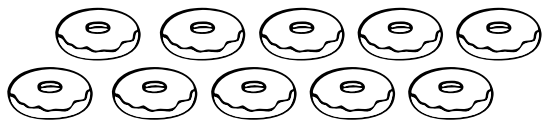
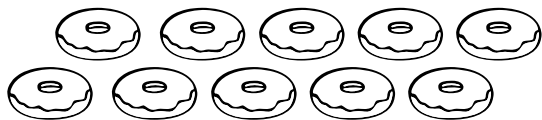
QUANTE CIAMBELLINE CI SONO IN TUTTO?

CI SONO ..... VASSOI.



$$\square + \square = \square$$

CI SONO ..... CIAMBELLINE.



$$\square + \square = \square$$

